MAKE A PUDSEY MASK

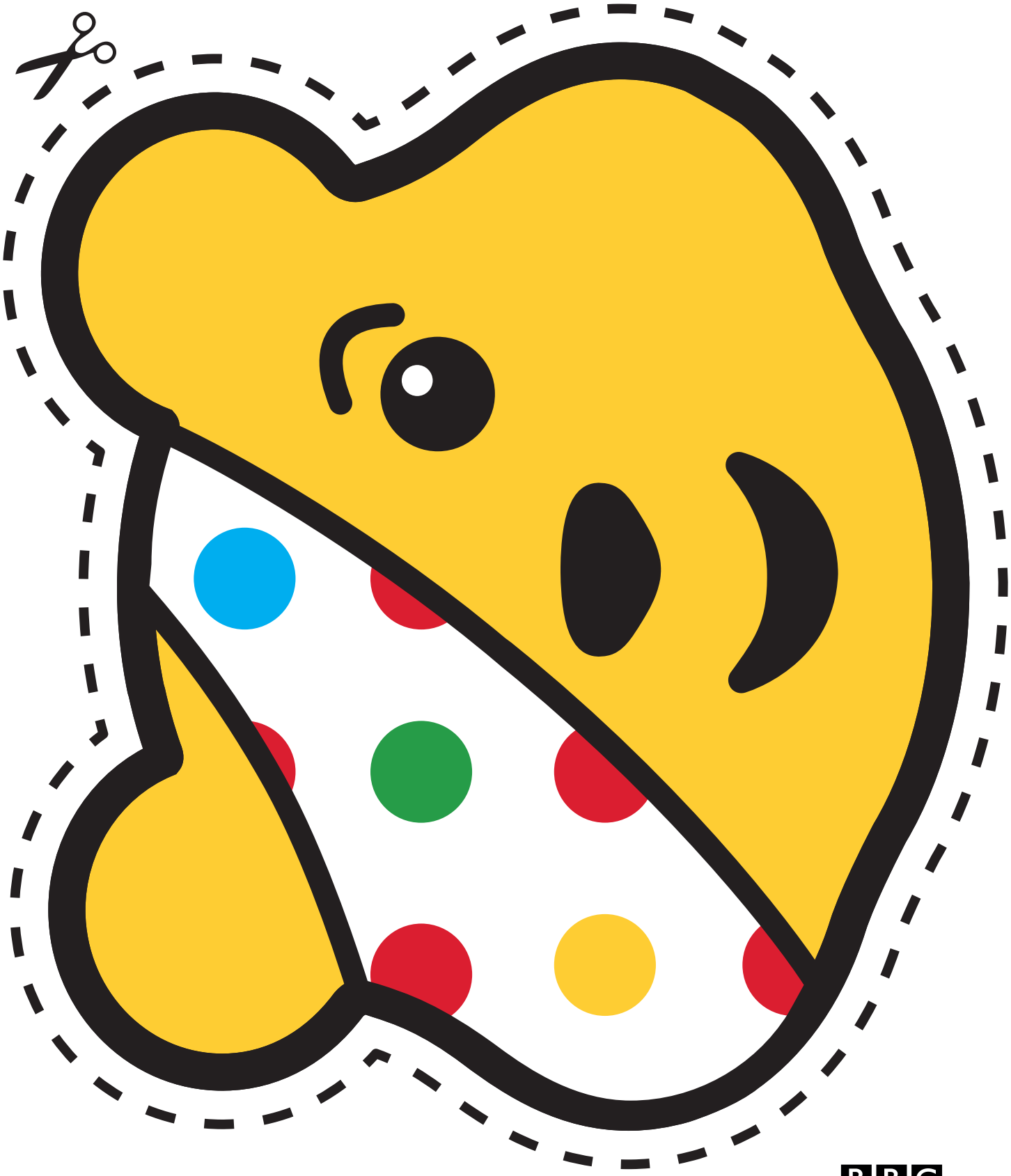

BBC Children in Need

MAKE A PUDSEY MASK

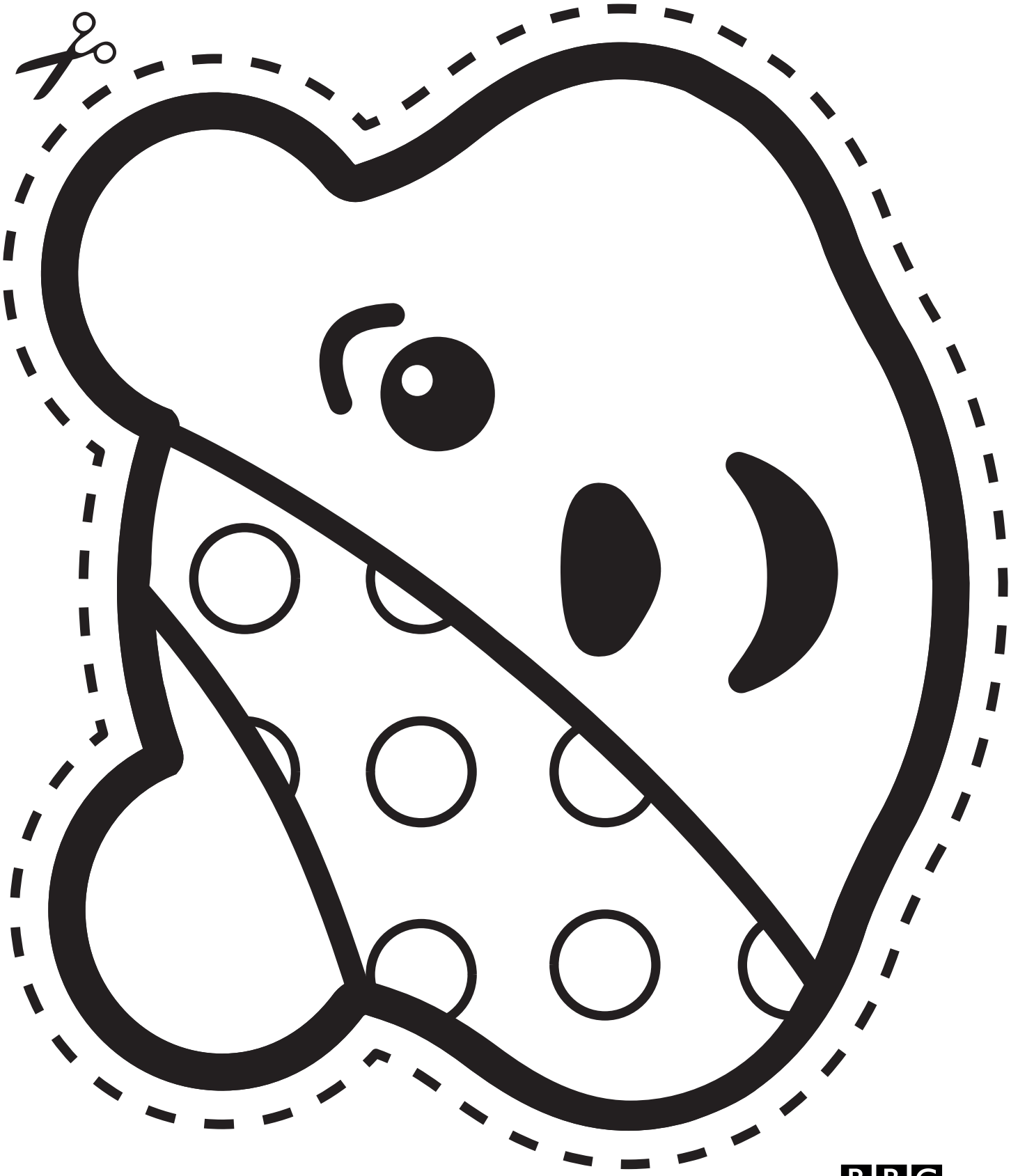

BBC Children in Need

PUDSEY WORDSEARCH

	E	K	F									Z	B	T	
T	Y	I	T	Y	E	L	L	O	W	H	R	L	Y	P	S
U	A	N	I	H	K	F	T	D	S	L	U	B	N	R	I
	Y	D	J	P	E	Y	U	J	T	S	F	W	T	M	
		N	E	L	U	G	H	U	H	Y	E	R	A	C	
	A	E	F	B	C	D	I	F	A	O	L	E	R	K	
I	R	S	F	E	E	H	S	T	P	H	E	I	T	A	U
R	D	S	Y	A	S	V	R	E	P	I	P	R	N	B	N
A	R	I	U	T	L	B	A	T	Y	U	O	R	T	W	I
E	X	D	O	L	Z	N	H	F	R	P	H	M	D	Y	T
B	H	P	J	K	S	V	E	G	P	L	L	O	G	T	E
	S	U	Y	C	O	M	M	U	N	I	T	Y	Q		
				I	L	C	S	M	T	G	E				
						S	F	I	U						

Can you spot all these words?

Bear	Happy	Spots
Blush	Hope	Support
Care	Kindness	Unite
Community	Pudsey	Yellow

BBC Children in Need

SOLVE THE WORD PUZZLES

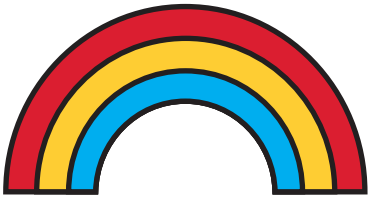

SOMEWHERE

PIGGY
RIDE

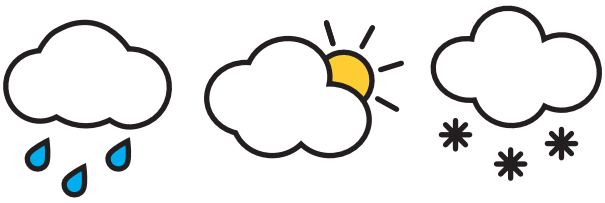

POTOOOOOOOOO

FEELING

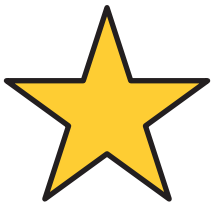

WISH

BAD WOLF

BBC Children in Need

BALANCE PUDSEY

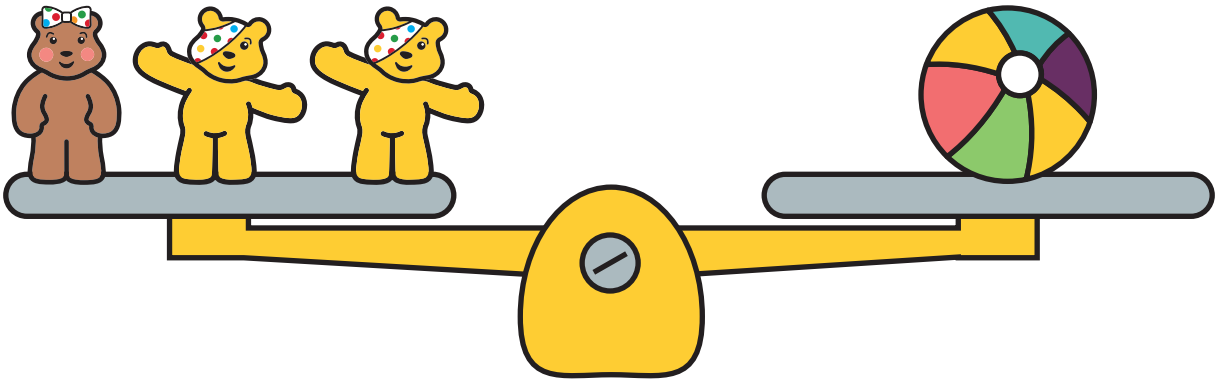

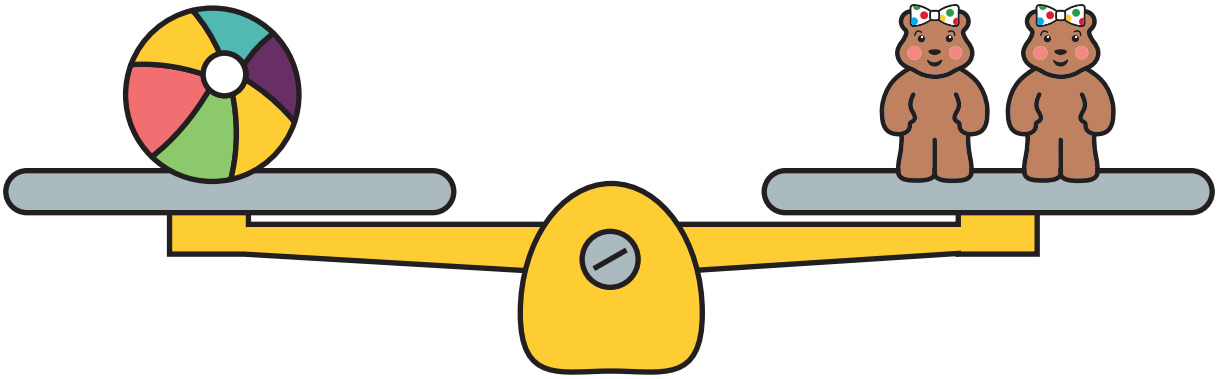

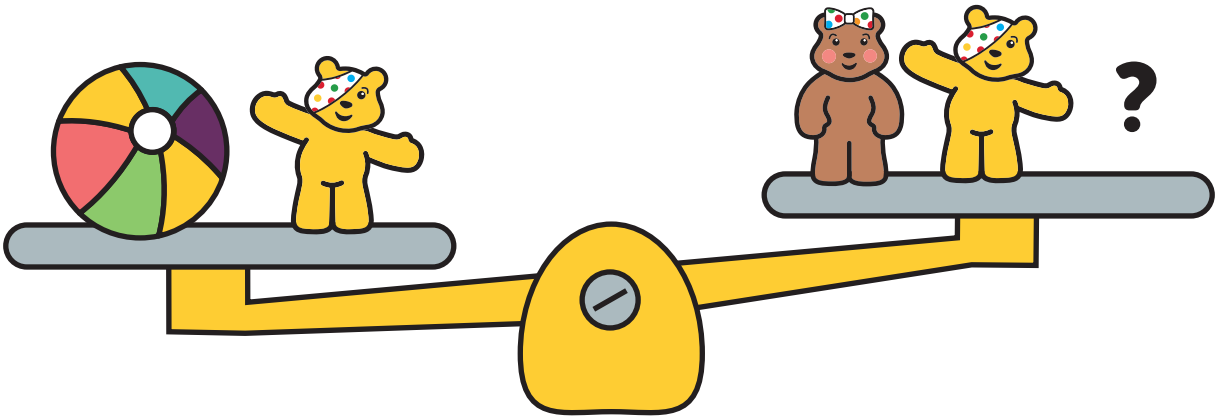

BBC Children in Need

PUDSEY SUDOKU

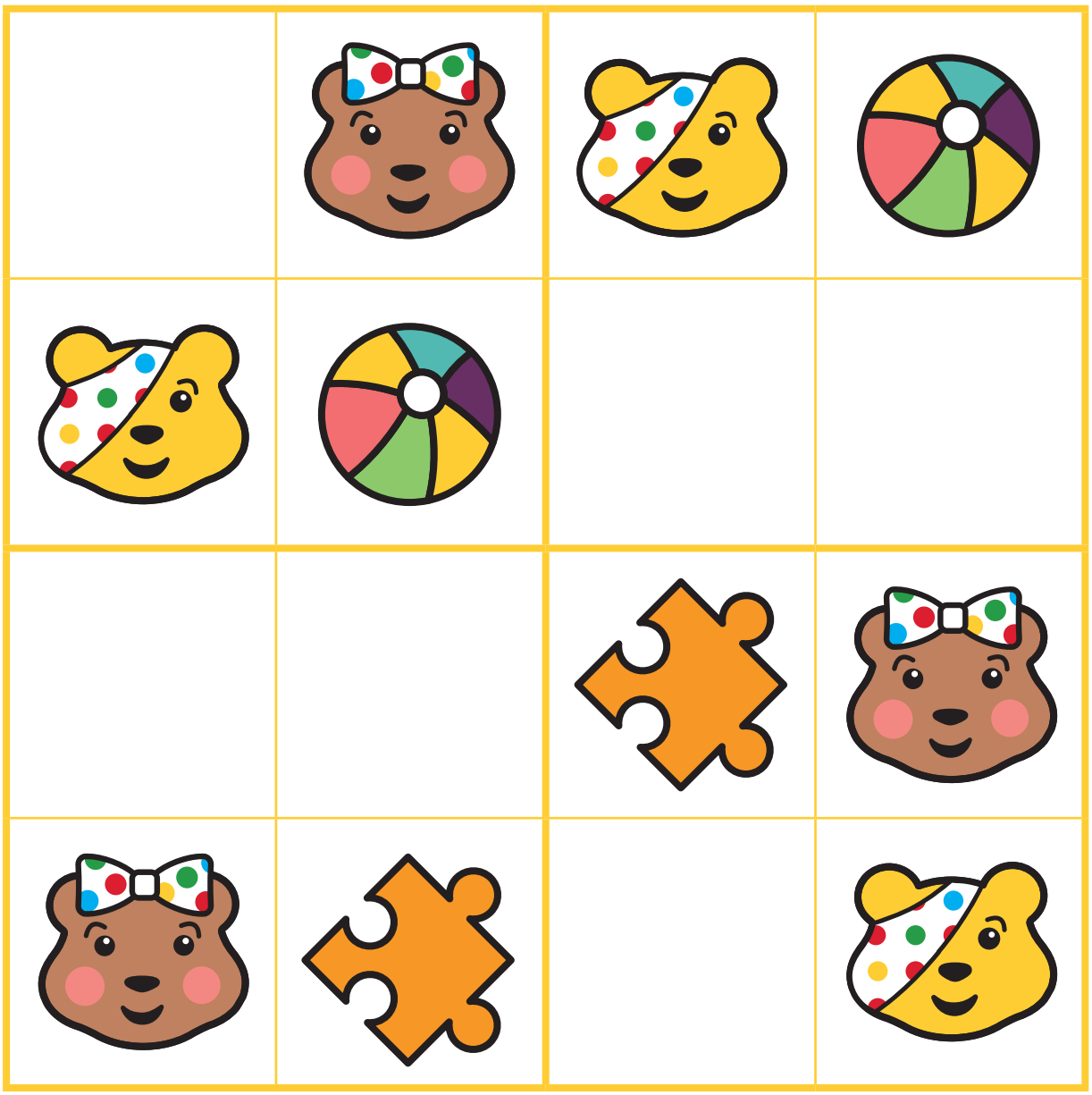

A

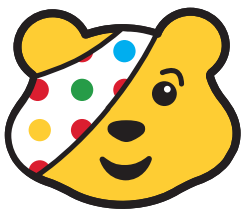

B

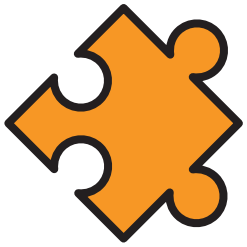

C

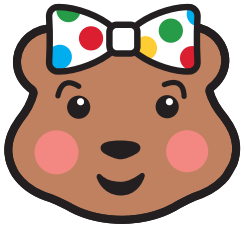

D

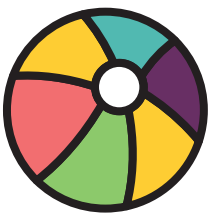

BBC Children in Need

PUDSEY SUMS

If...

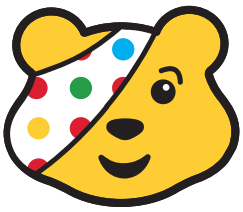 + 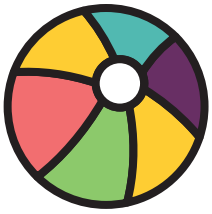 = 10

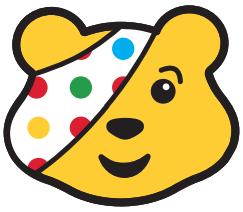 + 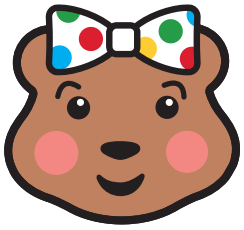 = 9

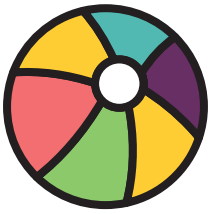 + 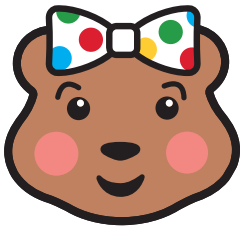 = 7

What is the total of...

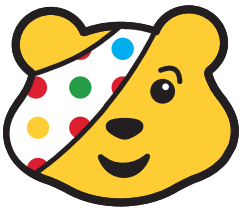 + 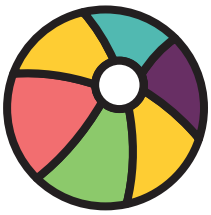 + 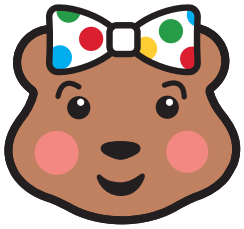 = ?

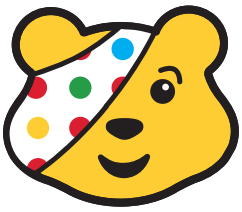 + 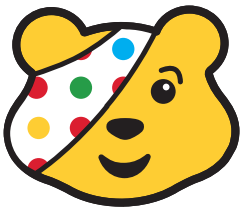 - 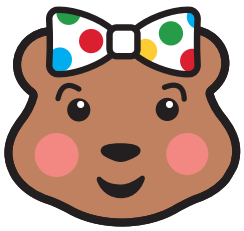 = ?

BBC Children in Need

PUDSEY MAZE

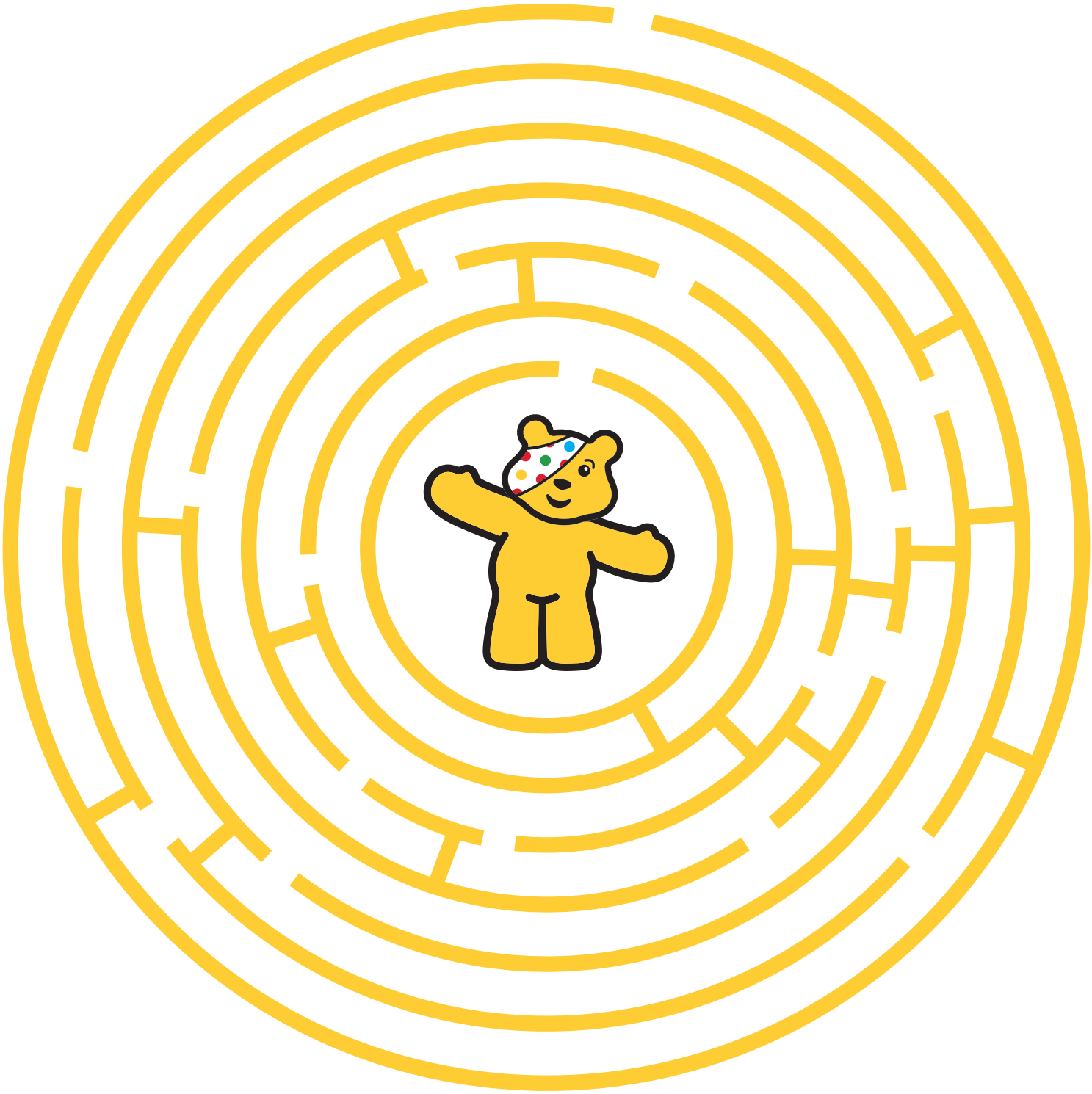

Start here!

BBC Children in Need

PUDSEY COLOURING SHEET

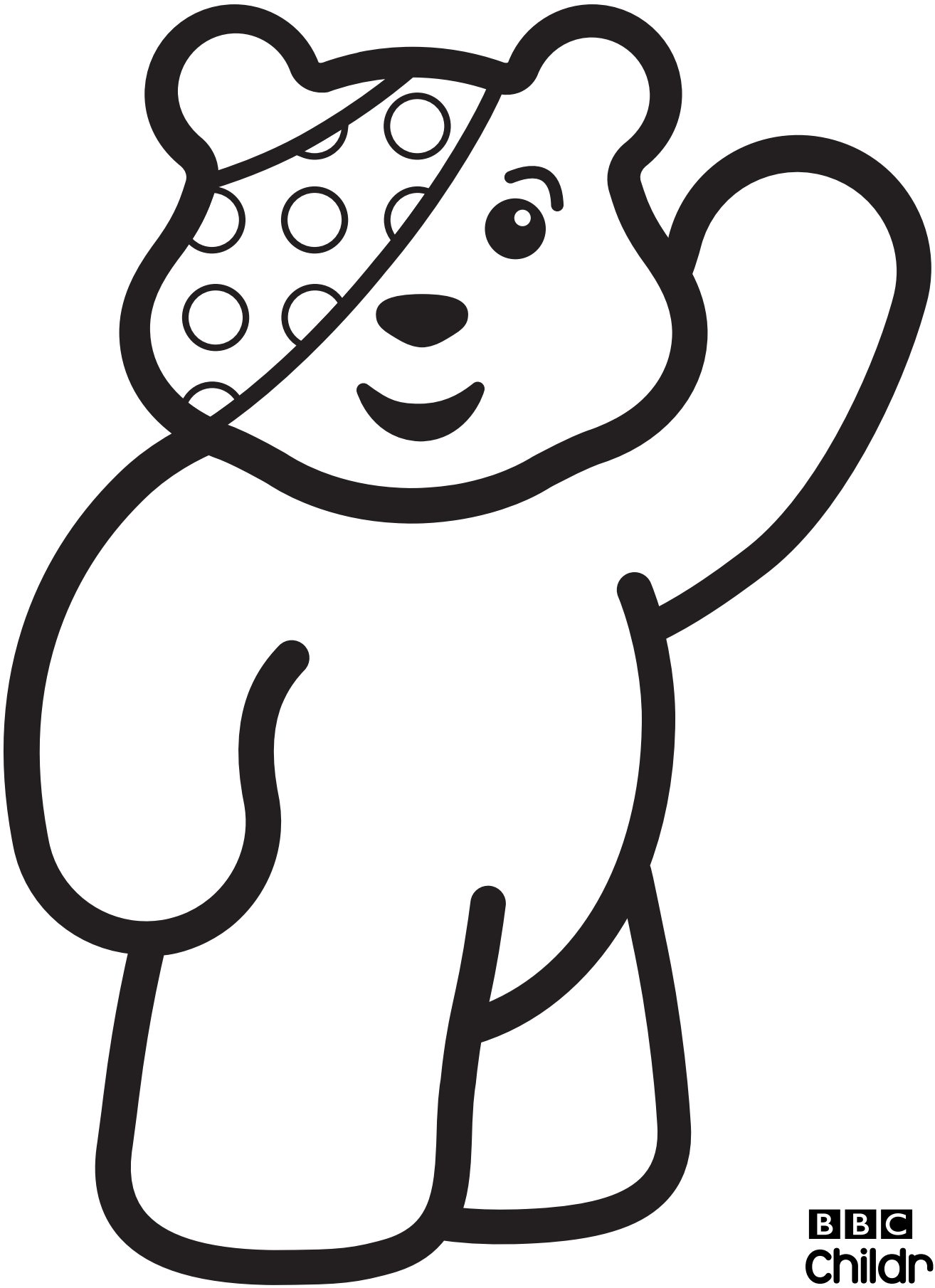

BBC Children in Need

BLUSH COLOURING SHEET

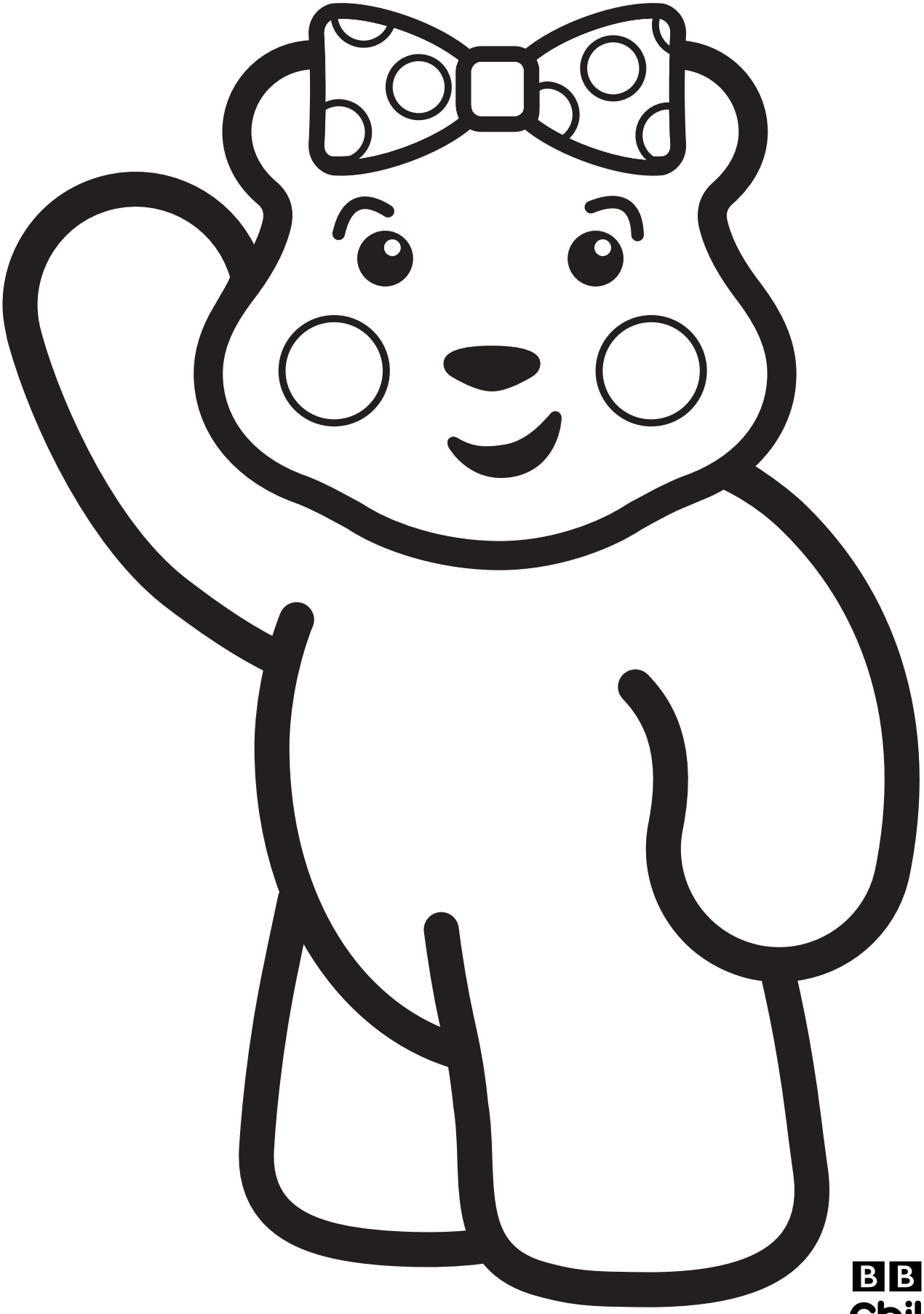

BBC Children in Need

DESIGN A BANDANA

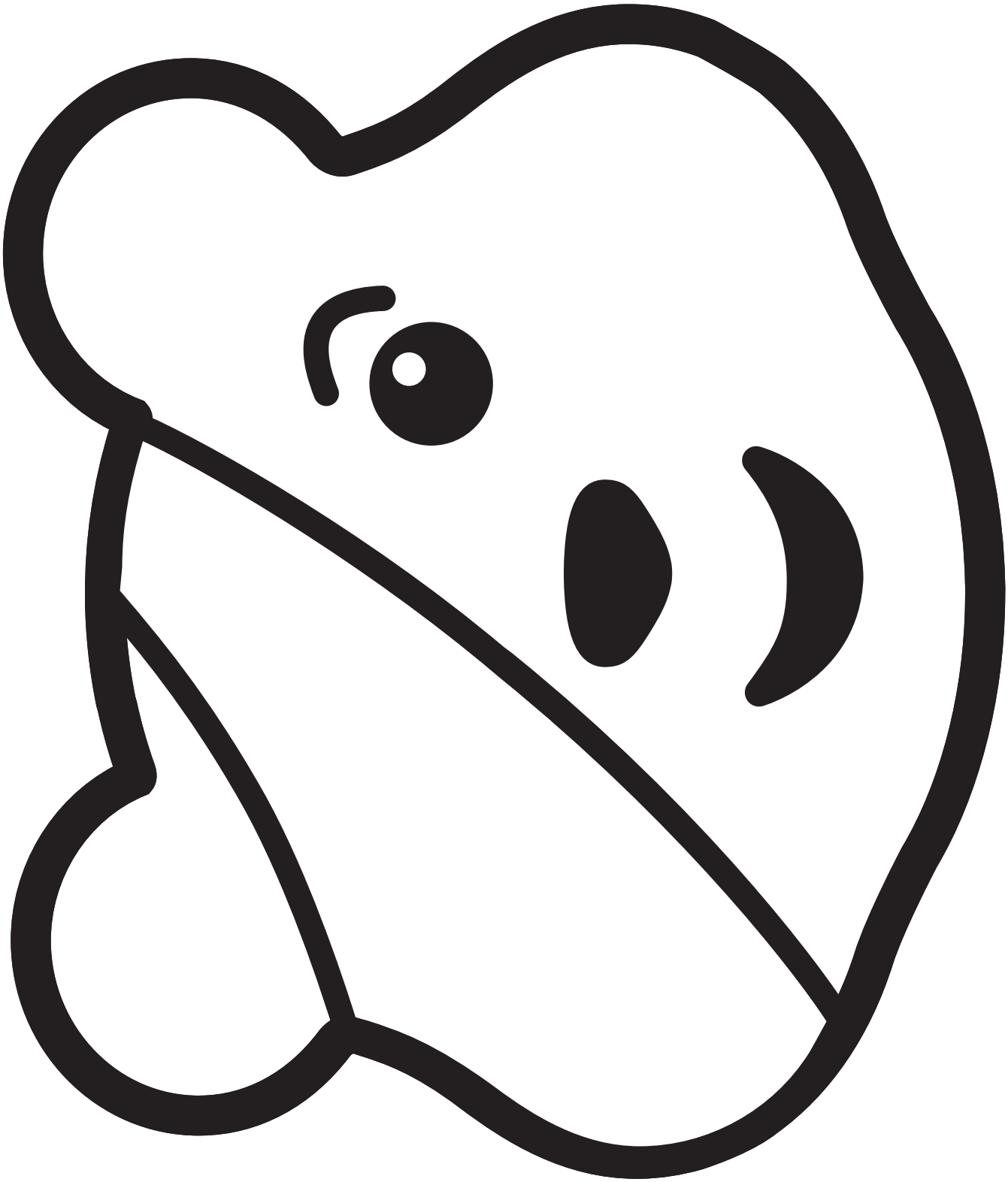

BBC Children in Need

ANSWER SHEET

PUDSEY WORDSEARCH

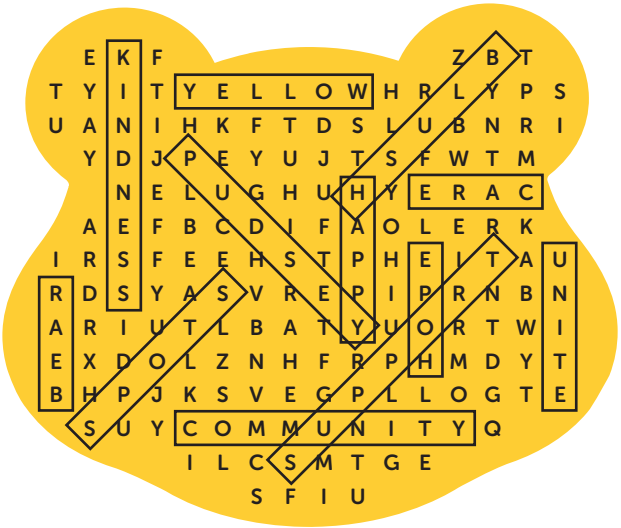

SOLVE THE WORD PUZZLES

SOMEWHERE 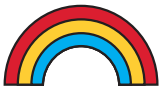	PIGGY RIDE
Somewhere over the rainbow	Piggyback ride
POTOOOOOOOOO	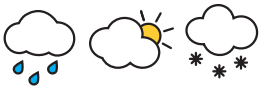 FEELING
Potatoes	Feeling under the weather
WISH 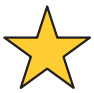	BAD WOLF
Wish upon a star	Big bad wolf

BALANCE PUDSEY

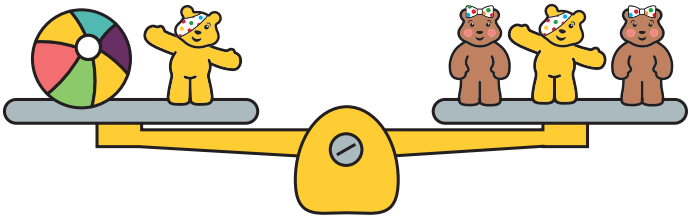

PUDSEY SUDOKU

B	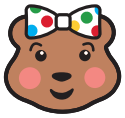	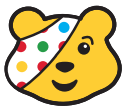	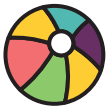
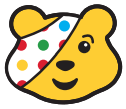	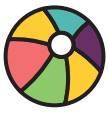	C	B
D	A	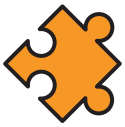	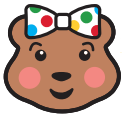
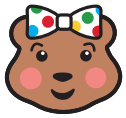	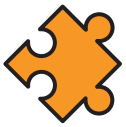	D	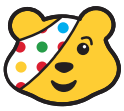

PUDSEY SUMS

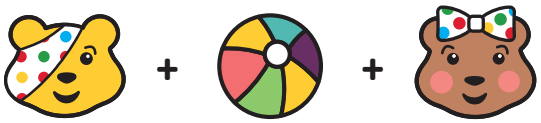 + + = 13

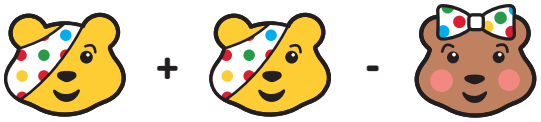 + - = 9

PUDSEY MAZE

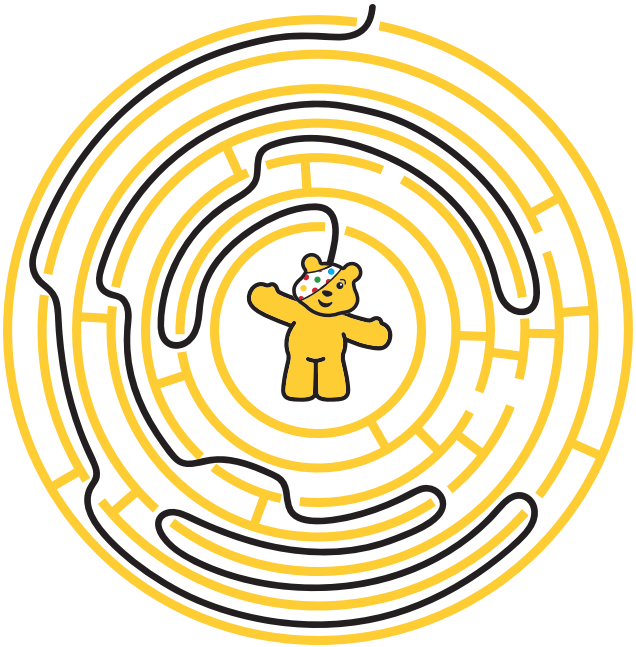

BBC Children in Need